Kansas City Area Teachers of Mathematics
2016 KCATM Contest

GEOMETRY AND MEASUREMENT TEST
GRADE 4

INSTRUCTIONS

- **Do not open this booklet** until instructed to do so.
- Time limit: **15 minutes**
- You **may use calculators** on this test.
- Use **3.14** as the approximation for pi.
- Mark your answer on the answer sheet by **FILLING in the circle.**
- You **may not use rulers, protractors, or other measurement devices** on this test.

Student Name _____ Student Number _____

School _____

51. What type of angle is shown below? 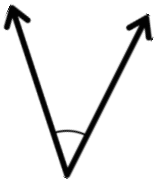	A. Obtuse B. Acute C. Right D. Straight E. None of the above
52. Which line is perpendicular to $\overline{TZ}$? 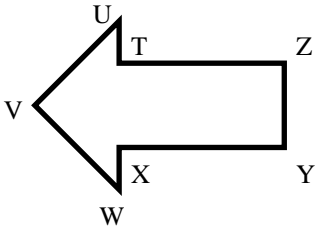	A. $\overline{TZ} \perp \overline{YX}$ B. $\overline{TZ} \perp \overline{VW}$ C. $\overline{TZ} \perp \overline{XY}$ D. $\overline{TZ} \perp \overline{UV}$ E. None of the above
53. Which figure shows a straight angle?	A. 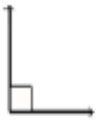 B. 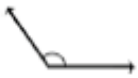 C. 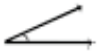 D. 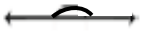 E. None of the above

54.

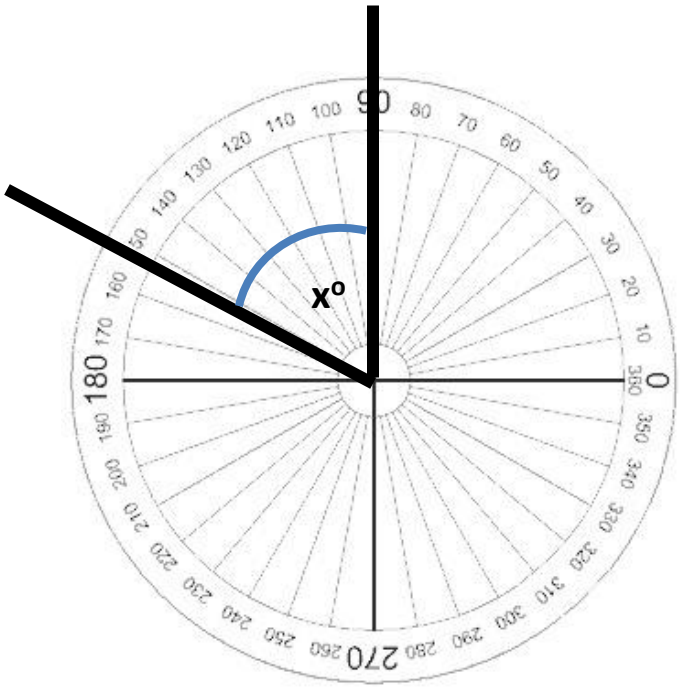

What is the **approximate** measure of the angle marked with the arc, **x°**, on the protractor?

A. 29°

B. 61°

C. 130°

D. 151°

E. None of the above

55.

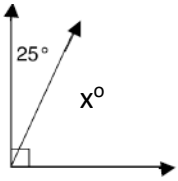

What is the **measure of the missing angle, x°**?

A. 25°
B. 65°
C. 90°
D. 155°
E. None of the above

56.

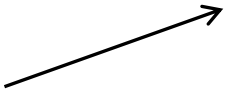

What is the **figure shown below**?

A. Line
B. Line segment
C. Ray
D. Angle
E. None of the above

57.

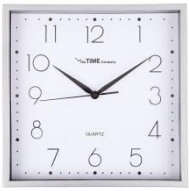

The hands of the clock form **what type of angle?**

A. obtuse
B. straight
C. right
D. acute
E. None of the above

58. If you stand up, extend your arms straight so that they are parallel with the floor, and then clench both hands into fists, **which figure have you created?**

A. 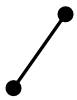

B. 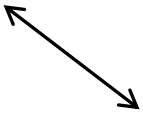

C. 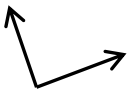

D. 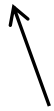

E. None of the above

59. Which figure on the right could be a **right angle**?

A. 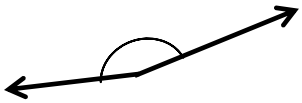

B. 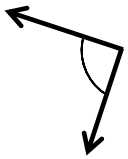

C. 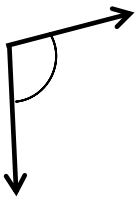

D. 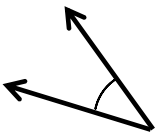

E. None of the above

60. Which pair of lines is **parallel**?	A. 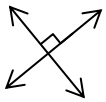 B. 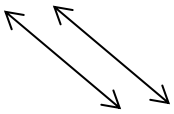 C. 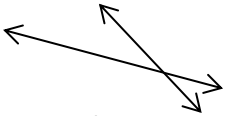 D. 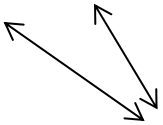 E. None of the above
61. Which pair of lines is **perpendicular**?	A. 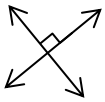 B. 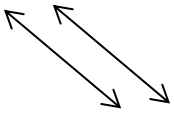 C. 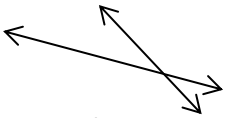 D. 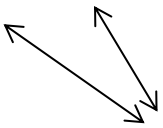 E. None of the above
62. Which pair of lines **<u>never</u> intersect**?	A. 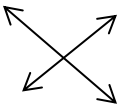 B. 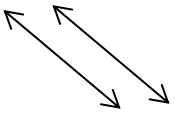 C. 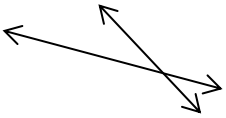 D. 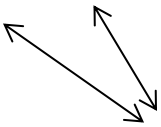 E. None of the above

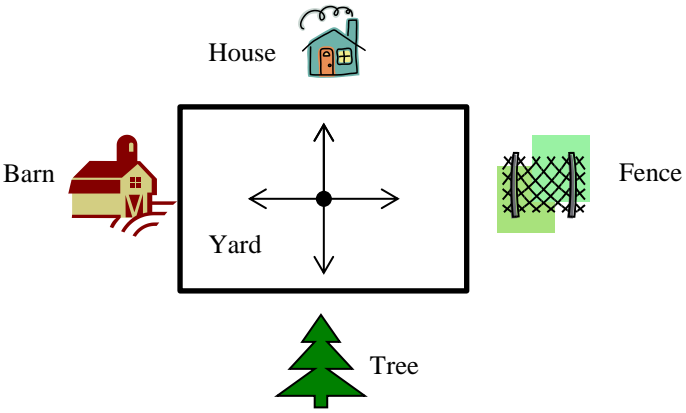

63. **<u>In the picture above</u>**, Jill, Shyan, and Barb stood in the middle of the yard and faced the barn. Jill turned 90° to the right. Shyan turned 180° to the left. Barb turned 270° to the left. **Name the object that Shyan is now facing.**

A. House B. Barn C. Fence D. Tree E. None of the above

64.

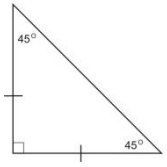

How could you **classify this triangle?**

A. Isosceles right triangle
B. Scalene right triangle
C. Obtuse isosceles triangle
D. Acute scalene triangle
E. None of the above

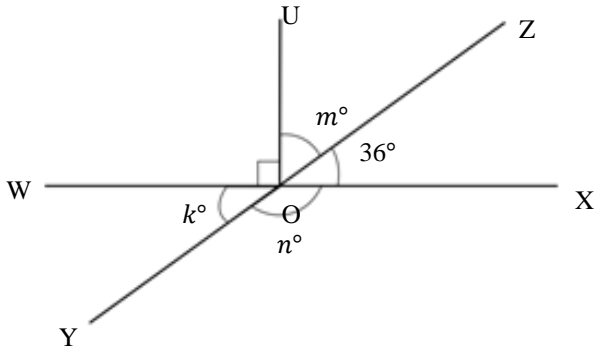

Use the figure below to answer *#65-67*.
Given: O is the intersection of $\overline{WX}$, $\overline{YZ}$, and $\overline{UO}$.
$m\angle XOZ$ is 36°.

65. What is the **measure of k°?**
A. $k°$ = 90°
B. $k°$ = 144°
C. $k°$ = 54°
D. $k°$ = 36°
E. None of the above

66. Which equation could be used to find the **measure of m°**?
A. $m°$ = 180° – 90°
B. $m°$ = 90° – 63°
C. $m°$ = 180° – 126°
D. $m°$ = 360° – 36° – 90°
E. None of the above

67. Select the equation you would use to find the **measure of n°.**

A. $n°$ = 90° – 36°
B. $n°$ = 180° – 36°
C. $n°$ = 360° – 90°
D. $n°$ = 180° – 126°
E. None of the above

68. **Convert the following measurements,** and then **select the set of answers that is listed correct in order of your answers.**

1 km = _____ m

4 km = _____ m

7 km = _____ m

_____ km = 18,000 m

A. 500; 2,000; 3,500 and 9

B. 1,000; 4,000; 7,000 and 18

C. 100; 400; 700 and 180

D. 10,000; 40,000; 70,000 and 180

E. None of the above

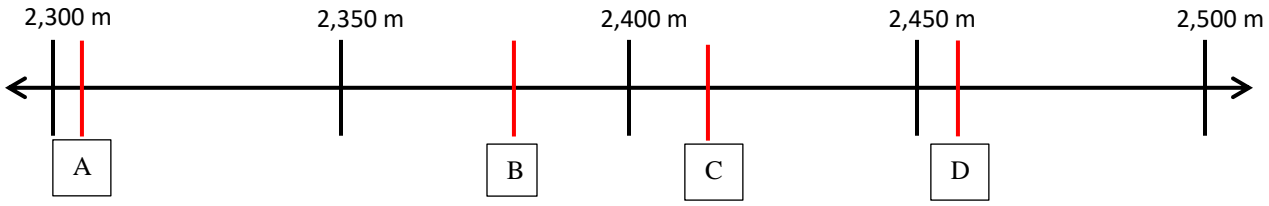

Use the number line below for problems #69-72. Select the <u>letter</u> that represents the value given in each statement.

69. 245,500 cm is **located on the number line <u>approximately</u> at which point?**

A. A B. B C. C D. D E. None of the above

70. 2 km 415 m is **located on the number line <u>approximately</u> at which point?**

A. A B. B C. C D. D E. None of the above

71. 2 km 305 m is **located on the number line <u>approximately</u> at which point?**

A. A B. B C. C D. D E. None of the above

72. 2,379 m is **located on the number line <u>approximately</u> at which point?**

A. A B. B C. C D. D E. None of the above

---

73. At football practice, the water jug was filled with 18 liters 530 milliliters of water. At the end of practice, there were 795 milliliters left. **How much water did the team drink?**

A. 7 liters 95 milliliters B. 10 liters 58 milliliters

C. 18 liters 455 milliliters D. 17 liters 735 milliliters

E. None of the above

74.

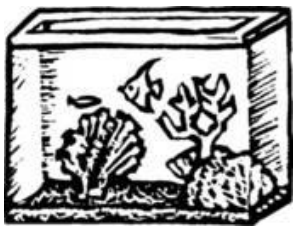

Petra's fish tank contains 9 liters 578 milliliters of water. If the capacity of the tank is 12 liters 455 milliliters of water, **how <u>many more milliliters</u> of water <u>does she need</u> to fill the tank?**

A. 3,123 mL B. 22,033 mL

C. 1,836 mL D. 2,877 mL E. None of the above

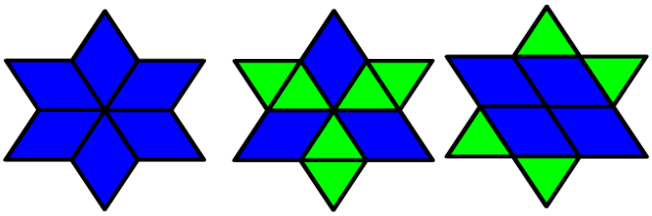

Use the information below for problems #75 and #76: *The Quilt-Block History of Pioneer Days* tells the story of how quilts fit into the lives of the pioneers who settle America. **Star quilt patterns are shown outlined below.**

75. **Identify the attribute that does <u>NOT</u>** describe the types of polygons **outlined in these quilt figures.**
   A. Triangles with equal side lengths show **equilateral triangles**.
   B. Quadrilaterals with two sets of parallel sides show the **parallelograms**.
   C. Quadrilaterals with at least one set of parallel sides show the **trapezoids**.
   D. Quadrilaterals with equal sides show the **rhombuses**.
   E. None of the above.

76. **Which decimal value do the 3 quadrilaterals represent** in the **<u>middle pattern</u>**?

A. 0.12 B. 0.50 C. 0.75 D. 0.33 E. None of the above

77. Abby walked 2 km 309 m from school to the store. Then, she walked from the store to her home. If she walked a total of 5 km, **how far was it from the store to her home?** Select the tape diagram that best represents this algorithm when **W = distance walked.**

A.

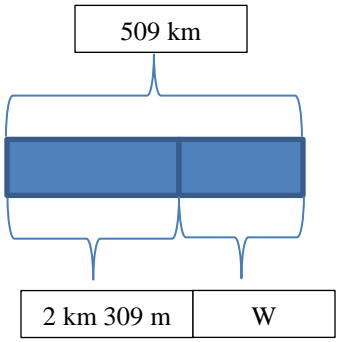

B.

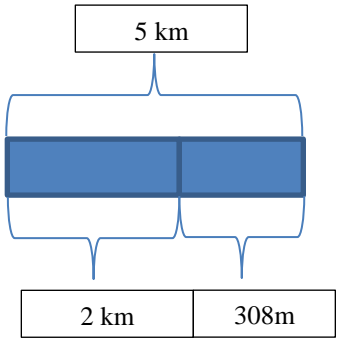

C.

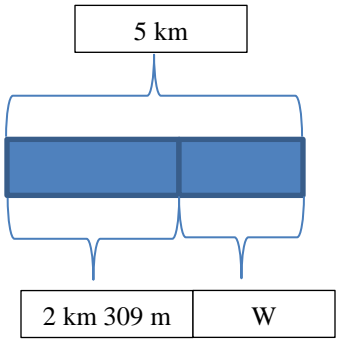

D.

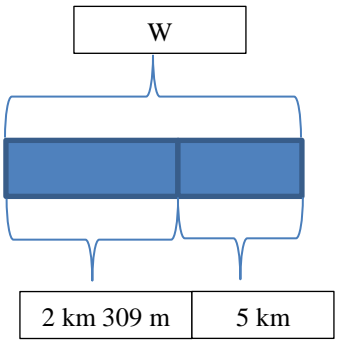

E. None of the above

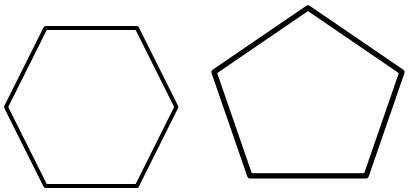

Use the regular polygons for the problems #78-80.

78. Use the pentagon to determine the number of lines of symmetry. What would be the number of **lines of symmetry** in this figure?

A. 4 B. 6 C. 5 D. 1 E. None of the above

79. If you were to **add a side to the pentagon**, you then have **what shape**?

A. hexagon B. trapezoid
C. octagon D. rhombus E. None of the above

80. **As the number of sides of a polygon increase, the shape gets closer to the appearance of a ____ and each interior angle becomes more ____.**

A. Stop sign, 135º B. Circle; acute
C. Line, 180º D. Circle; obtuse E. None of the above

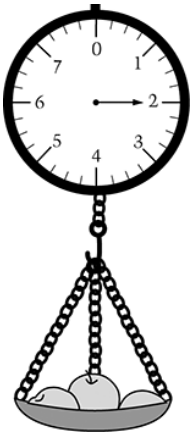

81. How much do these **apples weigh**?

A. 2 cups
B. 2 feet
C. 2 pounds
D. 2 quarts
E. None of the above

82. Kyle makes a 3-dimensional shape using 3 rectangles and 2 triangles as the faces. **Which of these could be his shape?**

A. 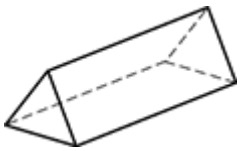
B. 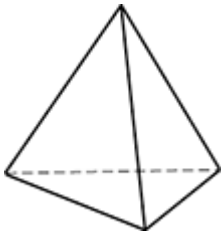
C. 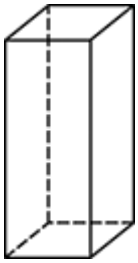
D. 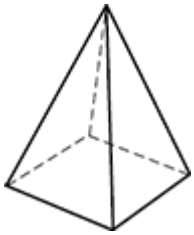

E. None of the above

83.

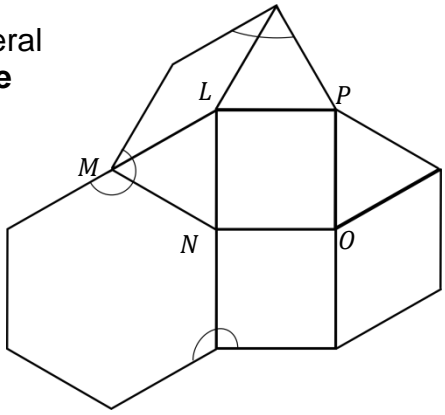

Given the compound figure where triangle LMN is equilateral and quadrilateral LNOP is a square. **What is the measure of $\angle MNO$?**

A. 150°
B. 160°
C. 180°
D. 90°
E. None of the above

84. If ΔDEF is equilateral and has a perimeter of 30 cm, then **what is the length of each side of the triangle?**

A. 90 cm
B. 15 cm
C. 10 cm
D. 12 cm
E. None of the above

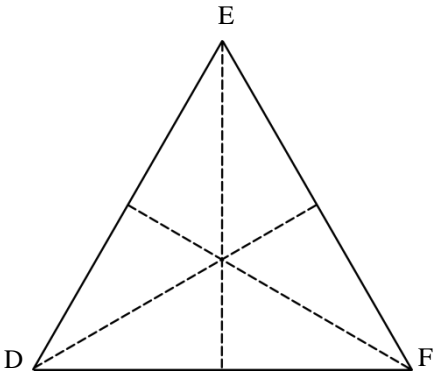

85.

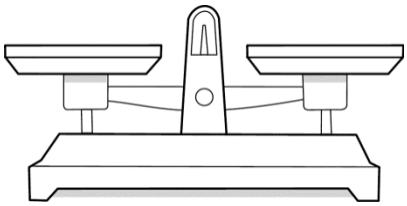

Jeff places a pineapple with a mass of 890 grams on a balance scale. **He balances the scale** by placing two oranges, an apple, and a lemon on the other side. Each orange has a mass of 280 grams. The lemon has a mass of 85 grams. **What is the mass of the apple?**

A. 135 g B. 415 g C.610 g D. 245 g E. None of the above

86. Given that you have 12 quarts in 3 gallons of milk, **what is the rule for converting gallons to quarts?**

A. Divide the number of gallons by 12.
B. Multiply the number of gallons by 4.
C. Multiply the number of quarts by 12.
D. Divide the number of quarts by 4.
E. None of the above

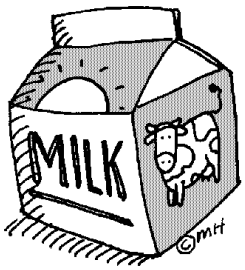

87. Susie has 3 quarts of milk. **How many pints does she have?**

A. 6 B. 12 C. 9 D. 24 E. None of the above

Find the following sums and differences for problems #88-90.

88. 4 yd. 2 ft. + 2 ft. = _____ yd._____ ft.

A. 1 yd., 5 ft. B. 6 yd., 4 ft.
C. 5 yd., 2 ft. D. 5 yd., 1 ft.
E. None of the above

89. 6 yd. 2 ft. + 1 yd. 1 ft. = _____ yd._____ ft.

A. 7 yd., 3 ft. B. 8 yd., 0 ft
C. 8 yd., 3 ft. D. 5 yd., 1 ft.
E. None of the above

90. 7 yd 1 ft – 5 yd 2 ft = _____ yd_____ ft

A. 1 yd., 3 ft. B. 1 yd., 2 ft.
C. 2 yd., 2 ft. D. 1 yd. 1 ft.
E. None of the above

Shade the correct answer!
Example: A ● C D E

Name_____

School _____

51.	A	B	C	D	E	71.	A	B	C	D	E
52.	A	B	C	D	E	72.	A	B	C	D	E
53.	A	B	C	D	E	73.	A	B	C	D	E
54.	A	B	C	D	E	74.	A	B	C	D	E
55.	A	B	C	D	E	75.	A	B	C	D	E
56.	A	B	C	D	E	76.	A	B	C	D	E
57.	A	B	C	D	E	77.	A	B	C	D	E
58.	A	B	C	D	E	78.	A	B	C	D	E
59.	A	B	C	D	E	79.	A	B	C	D	E
60.	A	B	C	D	E	80.	A	B	C	D	E
61.	A	B	C	D	E	81.	A	B	C	D	E
62.	A	B	C	D	E	82.	A	B	C	D	E
63.	A	B	C	D	E	83.	A	B	C	D	E
64.	A	B	C	D	E	84.	A	B	C	D	E
65.	A	B	C	D	E	85.	A	B	C	D	E
66.	A	B	C	D	E	86.	A	B	C	D	E
67.	A	B	C	D	E	87.	A	B	C	D	E
68.	A	B	C	D	E	88.	A	B	C	D	E
69.	A	B	C	D	E	89.	A	B	C	D	E
70.	A	B	C	D	E	90.	A	B	C	D	E

Shade the correct answer!
Example: A ● C D E

Name_____

School _____

ANSWER KEY

51.	A	●	C	D	E
52.	A	B	C	D	●
53.	A	B	C	●	E
54.	A	●	C	D	E
55.	A	●	C	D	E
56.	A	B	●	D	E
57.	●	B	C	D	E
58.	●	B	C	D	E
59.	A	●	C	D	E
60.	A	●	C	D	E
61.	●	B	C	D	E
62.	A	●	C	D	E
63.	A	B	●	D	E
64.	●	B	C	D	E
65.	A	B	C	●	E
66.	A	B	●	D	E
67.	A	●	C	D	E
68.	A	●	C	D	E
69.	A	B	C	●	E
70.	A	B	●	D	E
71.	●	B	C	D	E
72.	A	●	C	D	E
73.	A	B	C	●	E
74.	A	B	C	●	E
75.	A	B	C	D	●
76.	A	●	C	D	E
77.	A	B	●	D	E
78.	A	B	●	D	E
79.	●	B	C	D	E
80.	A	B	C	●	E
81.	A	B	●	D	E
82.	●	B	C	D	E
83.	●	B	C	D	E
84.	A	B	●	D	E
85.	A	B	C	●	E
86.	A	●	C	D	E
87.	●	B	C	D	E
88.	A	B	C	●	E
89.	A	●	C	D	E
90.	A	●	C	D	E